RAINFOREST

DISCOVERY FOR SCHOOLS

Rainforest
Stage 1

I walked in rainforest at

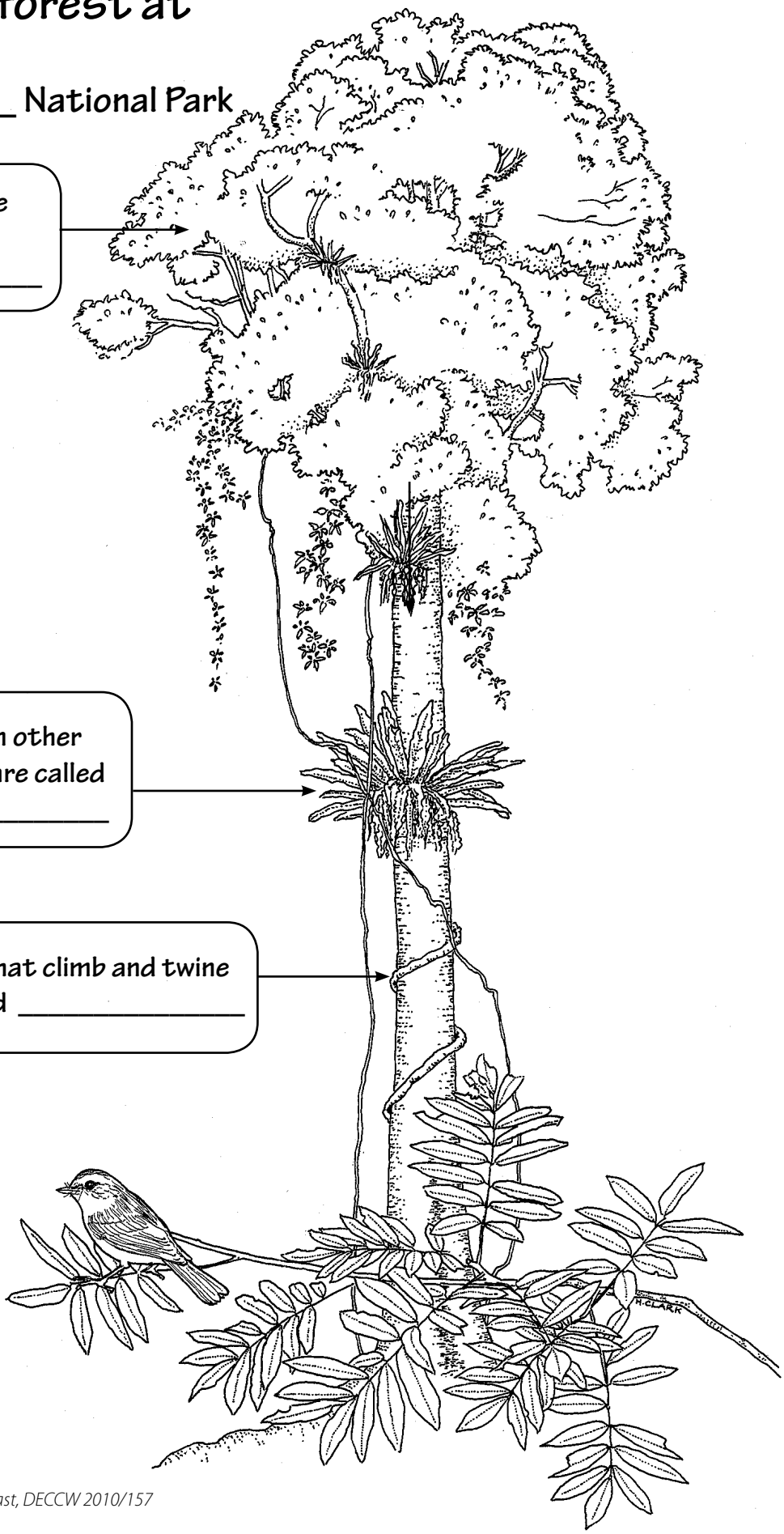

_____ National Park

The treetop area of the forest is called the _____

Plants which grow on other plants for support are called _____

Plants that climb and twine are called _____

RAINFOREST ANIMALS

Who am I?

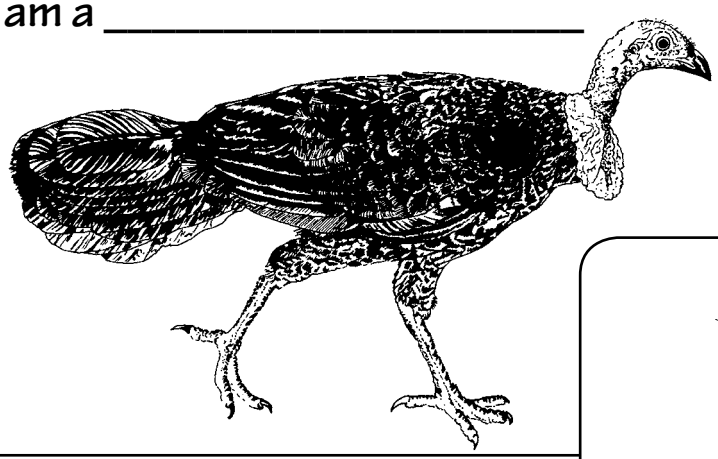

I am black with red and yellow on my head.
I scratch in the leaves for grubs.
I build a mound for my eggs.

I am a _____

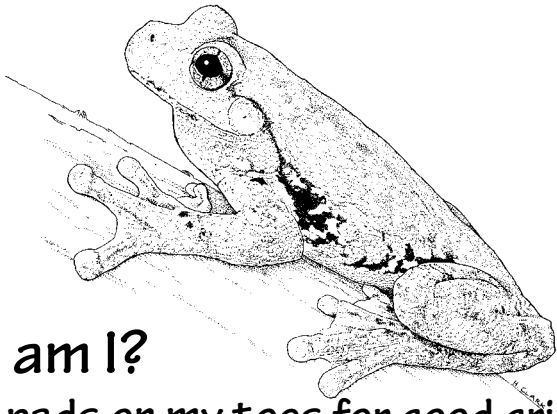

Who am I?

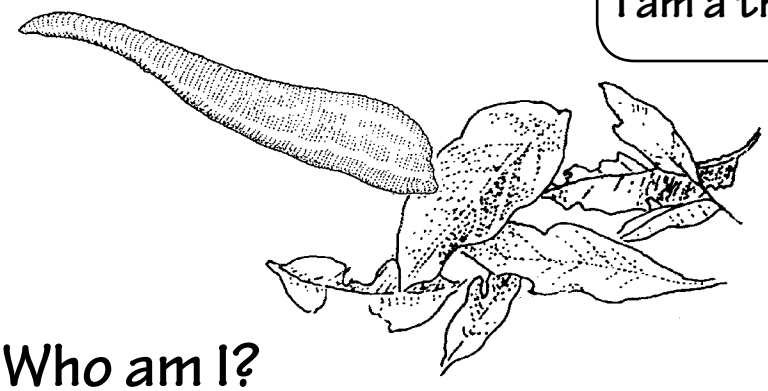

I have pads on my toes for good grip.
I search for insects amongst the leaves.

I am a tree _____

Who am I?

I live in moist leaf litter and wait.
I suck blood from animals for my food.

I am a _____

PROTECTING RAINFOREST

I look after rainforest because I -

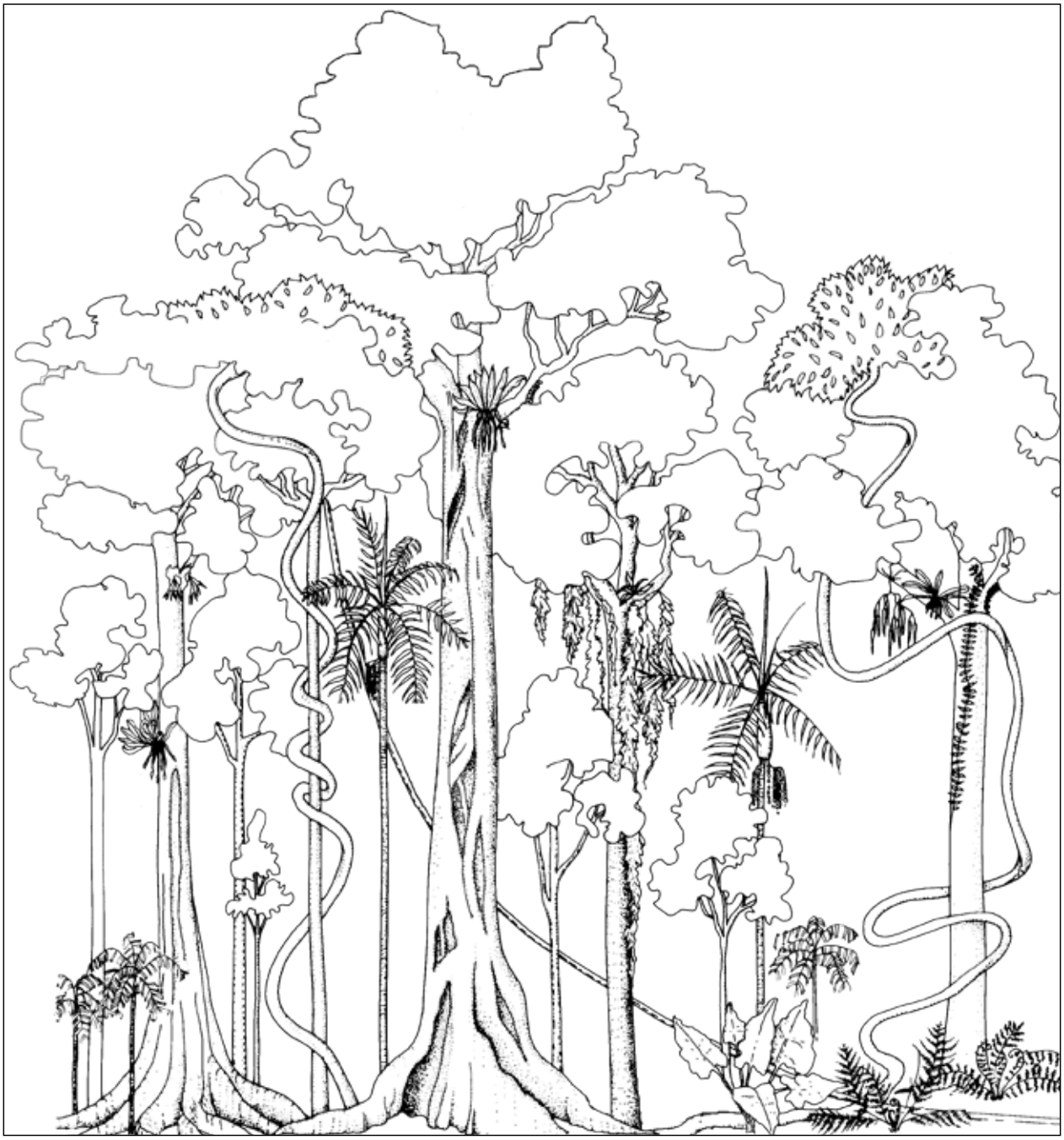

☐ Tell people what a small amount of this kind of forest is left

☐ Make sure my pets are kept at home where they can't hunt native wildlife

RAINFOREST

DISCOVERY FOR SCHOOLS

Rainforest
Stage 2

My class is visiting which national park?

_____National Park

In the World Heritage symbol what do the circle and the square mean?

_____

_____

_____

_____

_____

Research link: http://whc.unesco.org/en/emblem/

PATRIMONIO MUNDIAL · WORLD HERITAGE · PATRIMOINE MONDIAL

GONDWANA RAINFORESTS OF AUSTRALIA

Many NSW rainforests are included in the Gondwana Rainforests of Australia World Heritage Area.

My favourite word to describe rainforest is:

_____

Name one thing that rainforest needs to grow:

_____

What is flora?

_____

Name two plants which grow in the park.

_____

_____

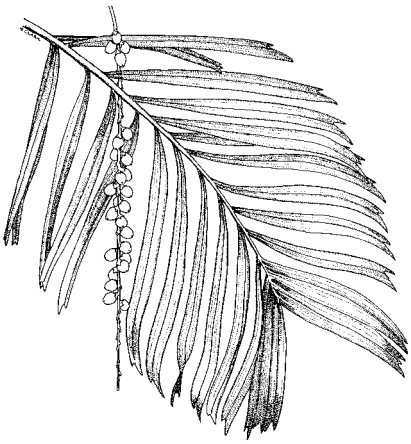

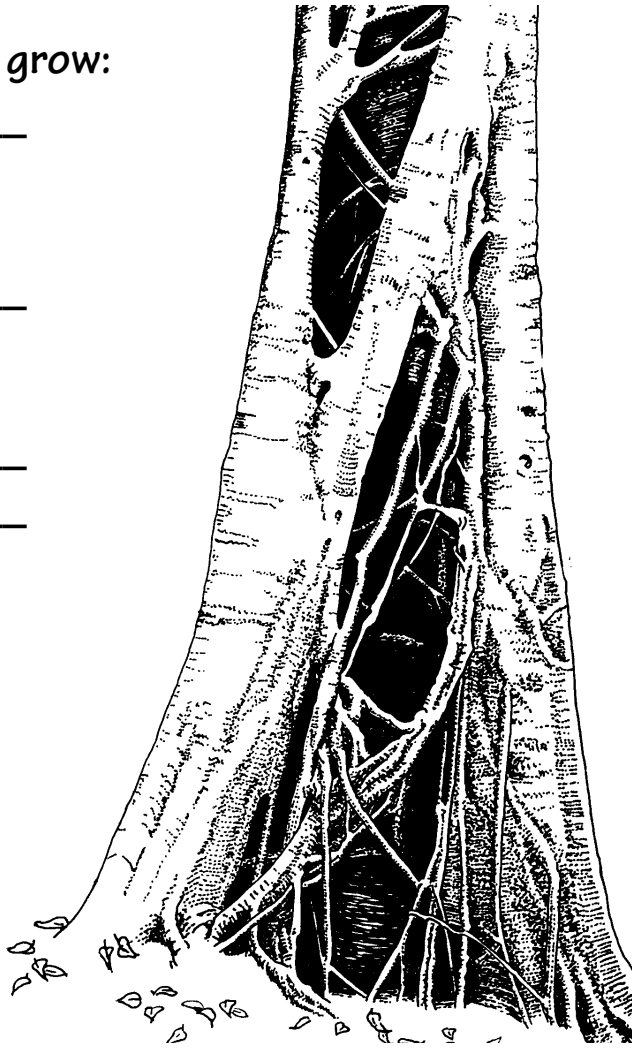

Name the three layers of the Rainforest

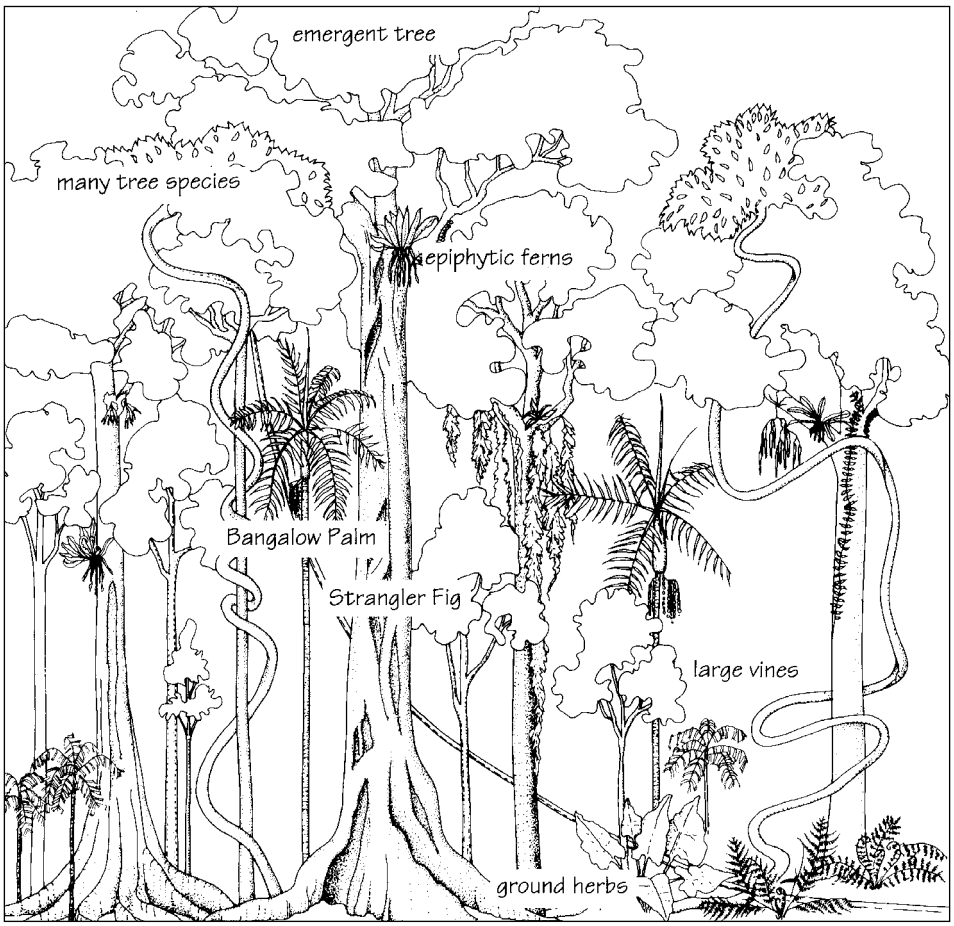

_____ Layer

_____ Layer

_____ Layer

Where do epiphytes live?

_____

Name one epiphyte

_____

Where do the plants living in the rainforest get their nutrients?

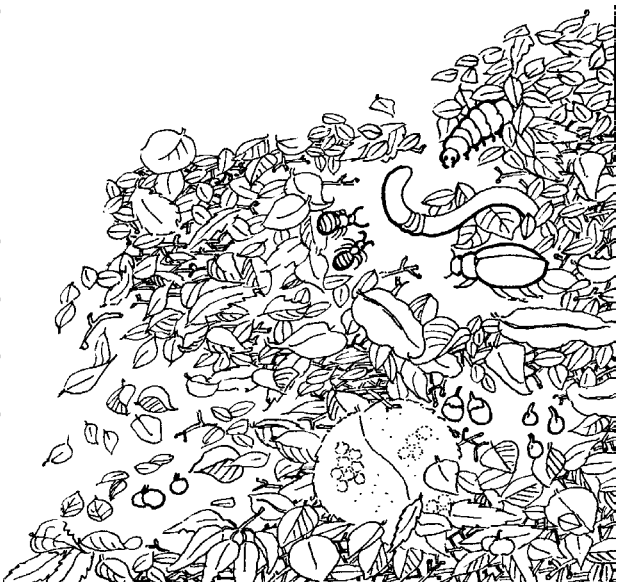

_____

_____

_____

_____

Which layer of the forest do these three animals live in?

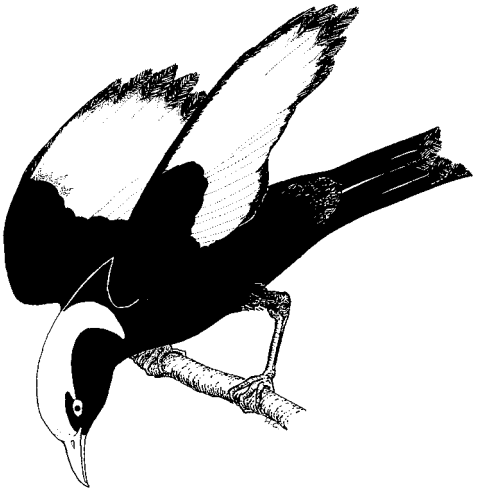

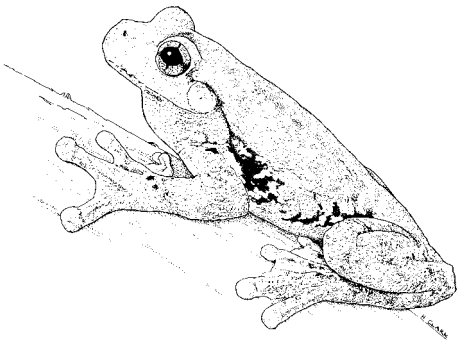

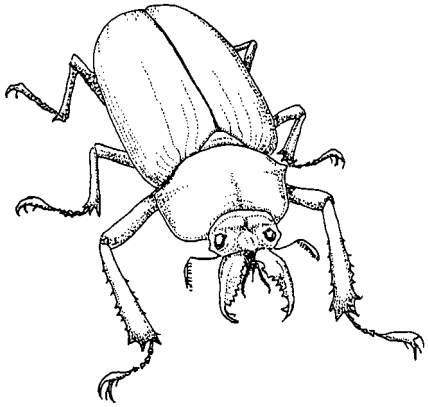

Regent Bowerbird lives in _____ Layer

Peron's Tree Frog lives in _____ Layer

Stag Beetle lives in _____ Layer

Why are Australian rainforests special?

_____

_____

_____

_____

What can destroy or damage rainforest?

_____

_____

_____

_____

What are some actions we can take to help rainforest to survive?

_____

_____

_____

_____

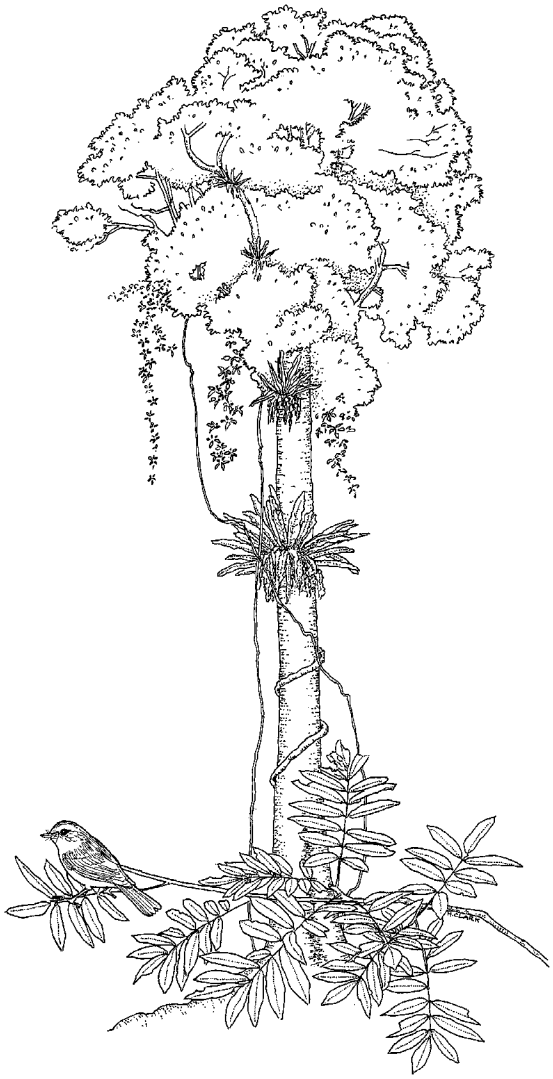

RAINFOREST

DISCOVERY FOR SCHOOLS

Rainforest
Stage 3

What is the importance of rainforests?

_____

_____

_____

In the World Heritage symbol what do the circle and the square mean?

_____

_____

_____

_____

Research link: http://whc.unesco.org/en/emblem/

Define rainforest by mentioning the canopy.

_____

_____

Name three types of rainforest found in NSW.

_____

_____

_____

What does rainforest need in order to grow?

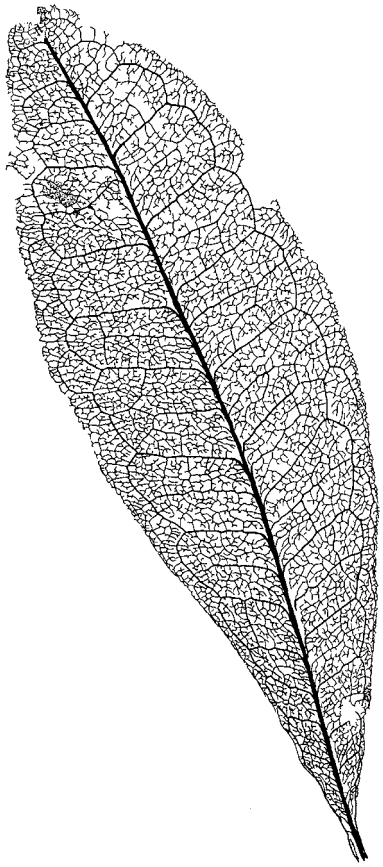

1. _____

_____

2. _____

_____

3. _____

_____

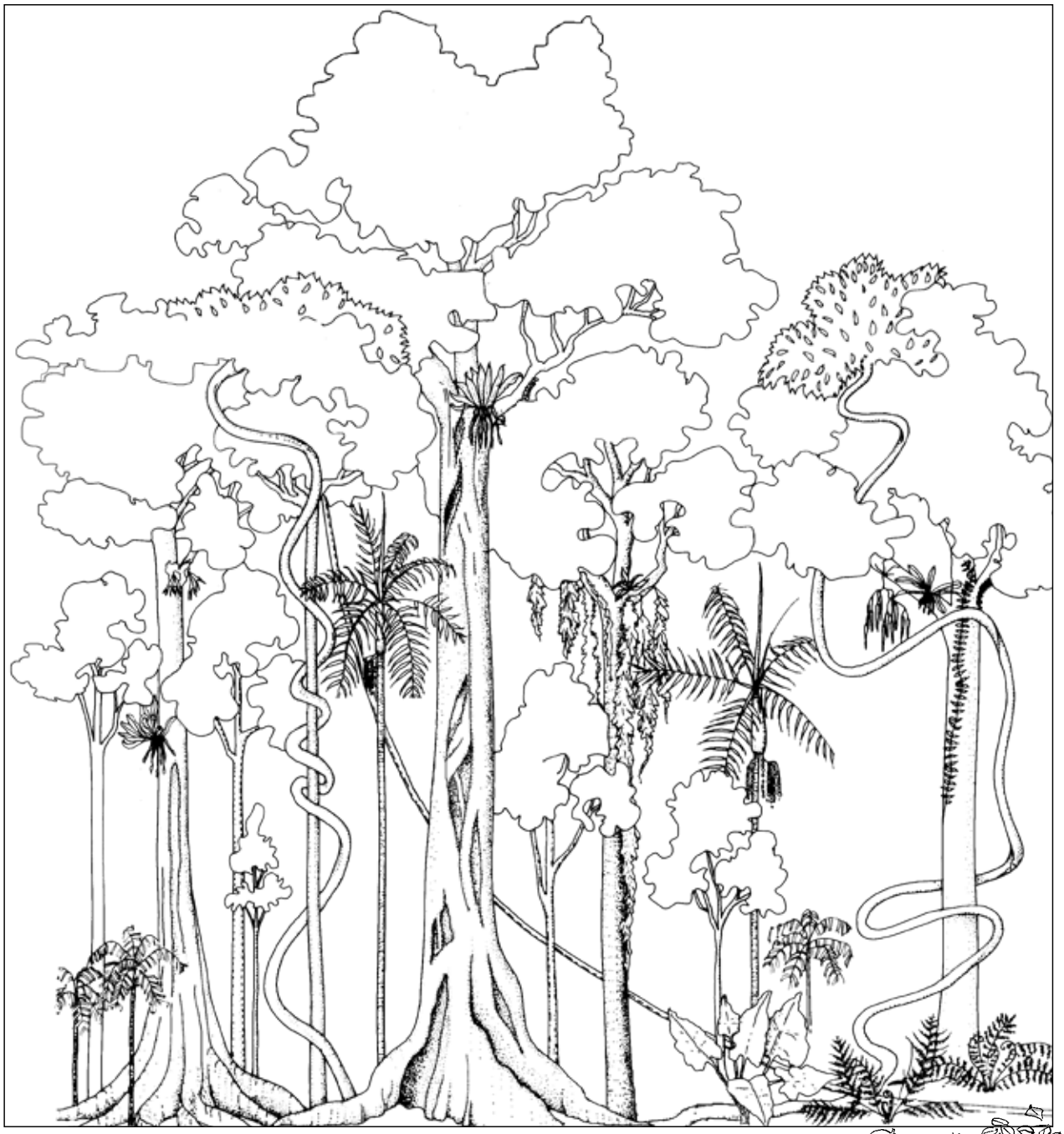

On the diagram below, label the following:

A buttress
The canopy layer
An epiphyte
Ground ferns
A mid-layer tree
An emergent tree
A vine
A herb

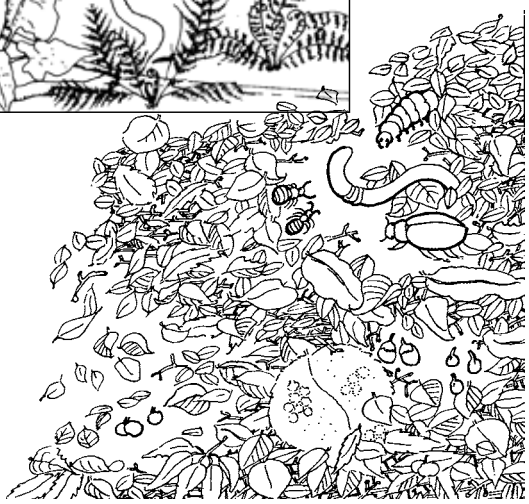

Where do the plants living in the rainforest get their nutrients?

_____

_____

_____

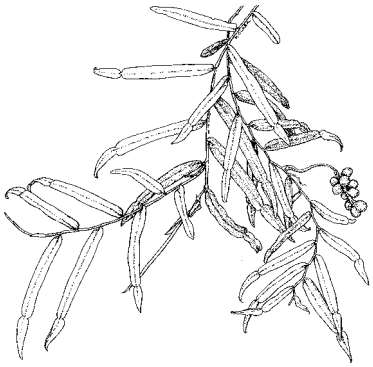

Number the plants from the list of names and describe what strategies they use to grow in the dense, shady rainforest.

No.

1. King orchid

_____

_____

_____

2.

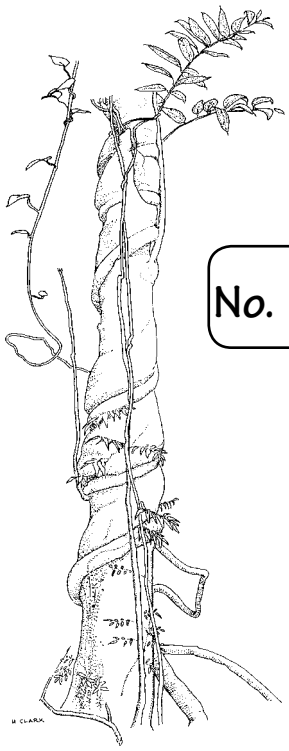

Vines

_____

_____

_____

No.

3. Strangler fig

_____

_____

_____

4. Cunjevoi lily

_____

_____

_____

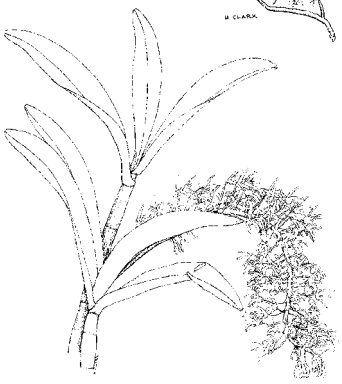

No.

5. Pothos

_____

_____

_____

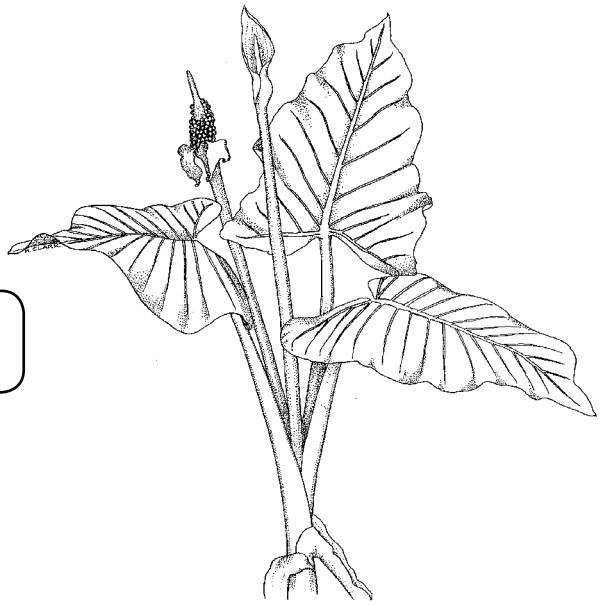

No.

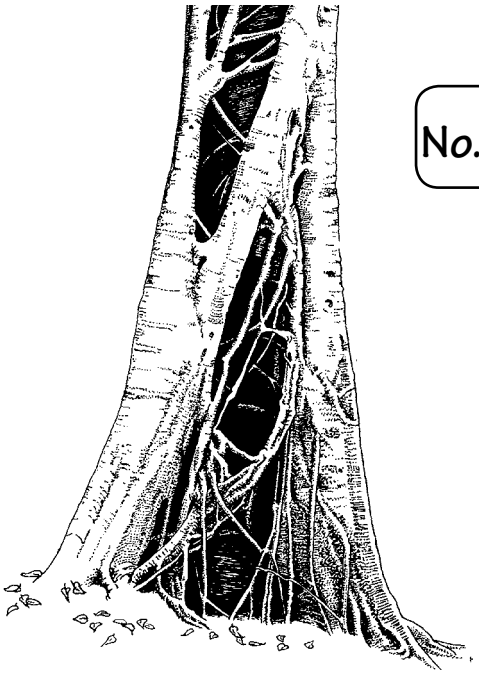

No.

What roles do insects play in the rainforest?

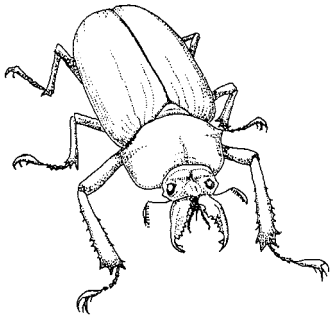

_____

_____

_____

For each of the birds below, what layer of the forest do they live in and what food do they eat

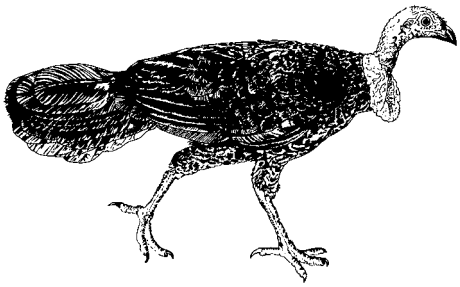

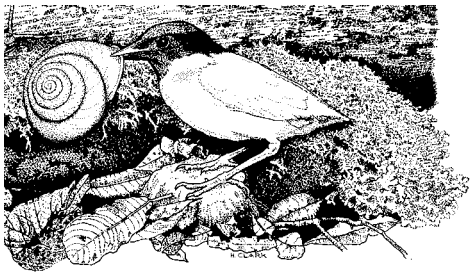

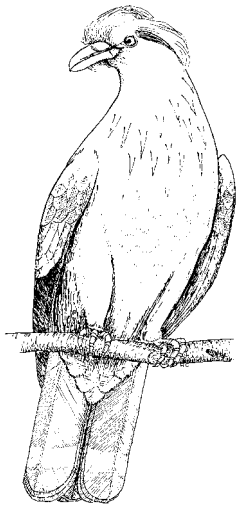

Brush Turkey

_____

_____

Noisy Pitta

_____

_____

Topknot Pigeon

_____

_____

Name these animals which might be found in the rainforest

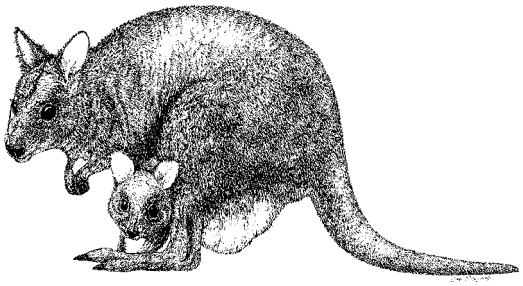

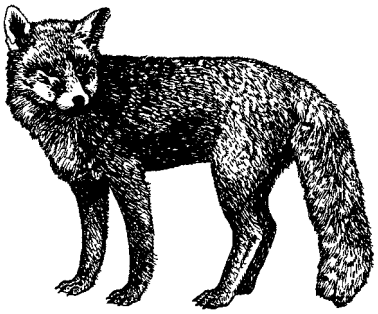

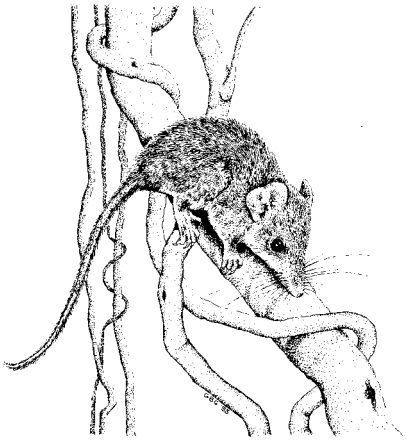

_____

_____

_____

Which animal should not be there and why?

_____

_____

How did Aboriginal people use rainforest.

_____

_____

_____

_____

Describe in your own words how rainforest in NSW has been reduced by human activities.

_____

_____

_____

_____

_____

_____

What are some of the ways NSW National Parks and Wildlife Service tries to protect rainforest from visitor impacts?

_____

_____

_____

_____

_____

_____

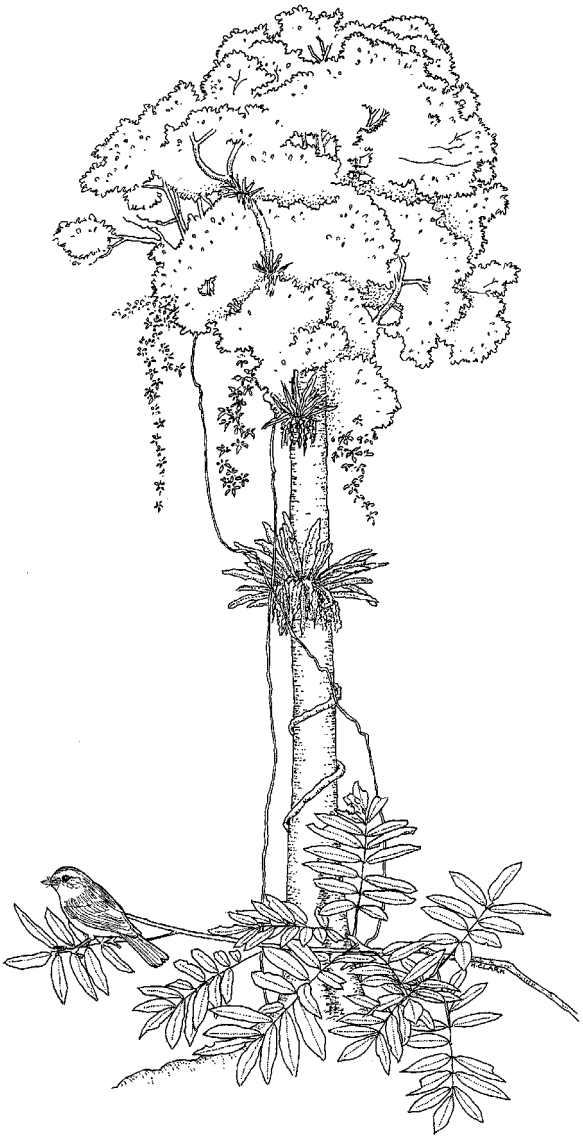

What other actions can be taken to conserve rainforest?

_____

_____

_____

_____

_____

_____